Practice 11.1

Name_____

Solve the system of equations graphically.

1)

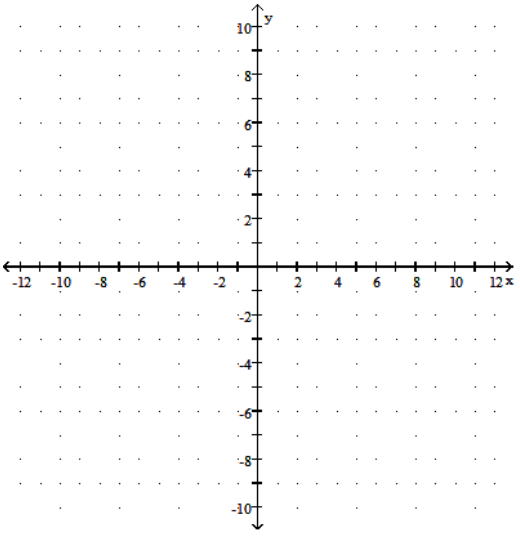

$x - y = 4$
$x + y = 8$

2)

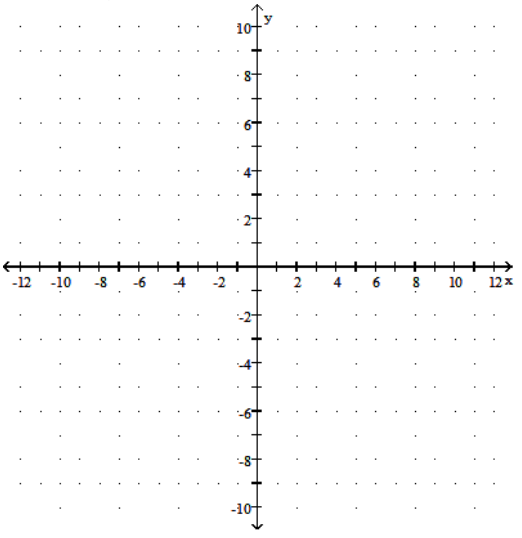

$x = y - 4$
$4x = 2y$

3)

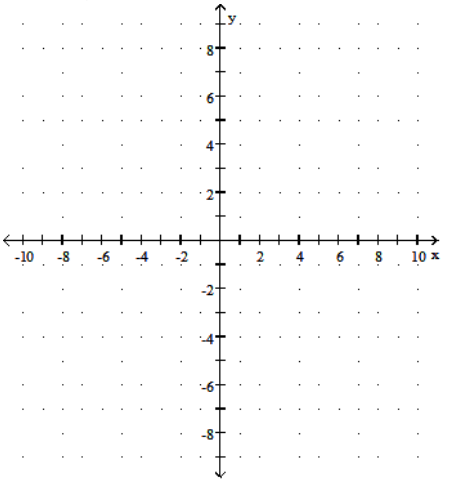

$x + 5y = -25$; $y = -14 - 2x$

Answer Key
Testname: WKS_11.1

1) (6, 2)
2) (4, 8)
3) (-5, -4)